Name: Mathematics Homework 2

If you have access to the Internet, you can use www.achildsguideto.com to help you to get your homework correct.

See if you can answer the following questions:

1.

Smallest					Largest

910 91 9001.2 912

9.1 91.02

2.

Write down Nine hundred and six point four in figures.

3.

Write down 34.705 in words.

4.

Write down 308.251 in words.

5.

Calculate 45 + 39.02 + 302.9 + 12

Show your working and put your answer in the box on the right.

6.

Calculate 809.2 + 62 + 0.24 + 2.453

Show your working and put your answer in the box on the right.

7.

Draw a line pairing up the numbers that add up to make 10.

	6.82
8.21	6.75
3.18	9.02
0.98	2.79
	0.02
3.25	1.79

8.

Smallest					Largest

2.1 201 20.1 21.02

2.01 21

9.

Draw a line pairing up the numbers that add up to make 100.

12.4	39.00
	62.5
61	62.05
37.5	87.6
	81.53
18.47	91.53

10. This question is the optional challenge. See if you can work out how to do it.

Calculate 200 – 53.7

Show your working and put your answer in the box on the right.